Knowing British Coins and Notes

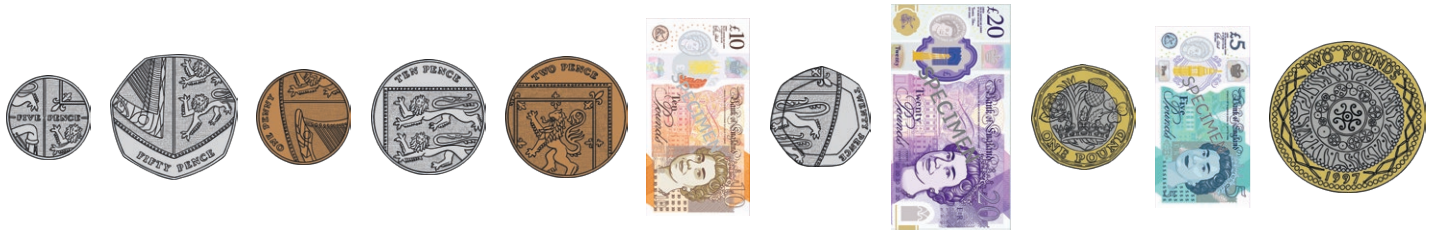

A: Match each coin or note to the correct amount.

1p 2p 5p 10p 20p 50p £1 £2 £5 £10

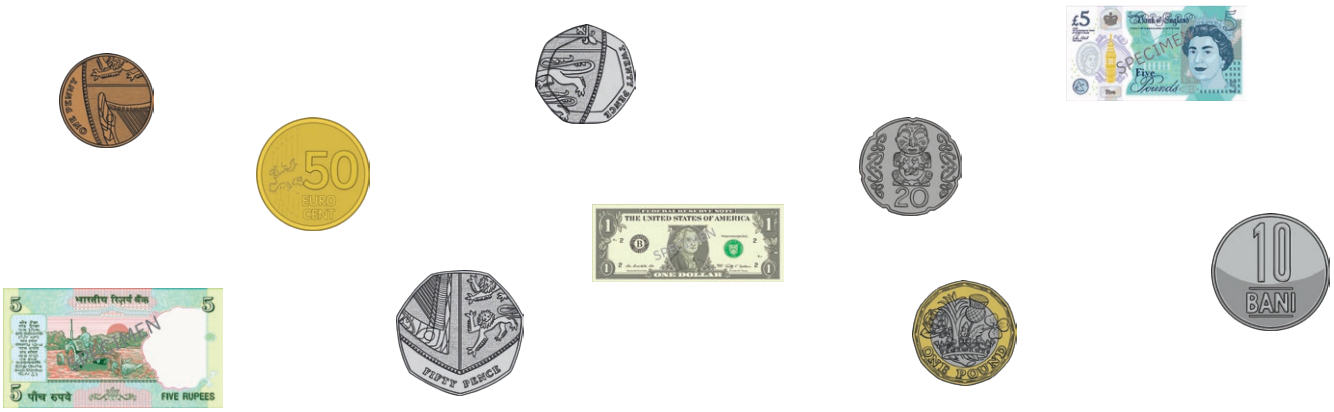

B: Circle the British coins and notes.

C: Add the two coins together to give you the total.

Coin 1	Coin 2	Total
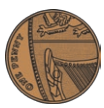	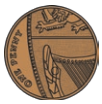	
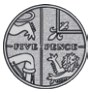	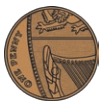	
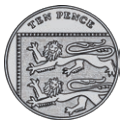	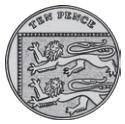	

Coin 1	Coin 2	Total
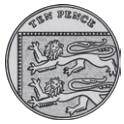	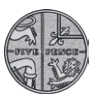	
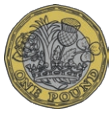	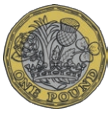	
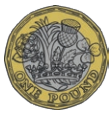	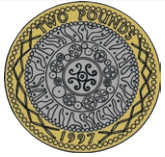	

Knowing British Coins and Notes
Answers

A: Match each coin or note to the correct amount.

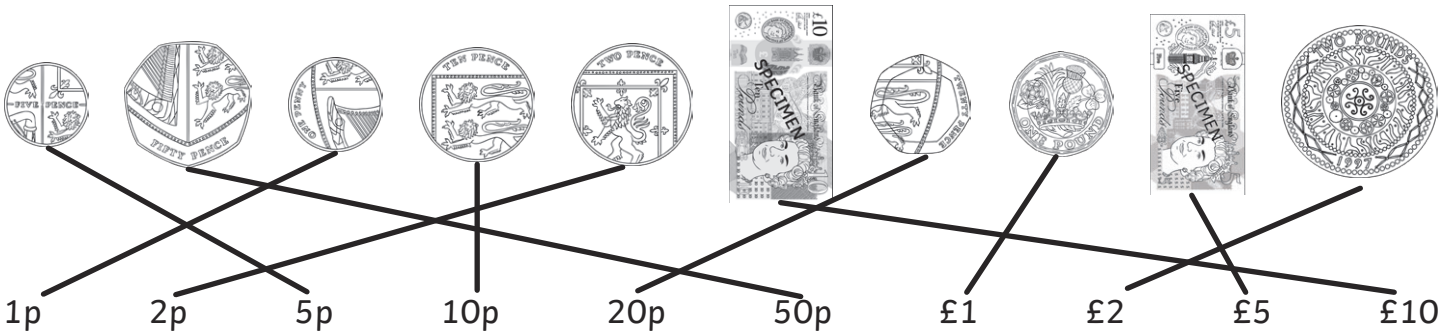

B: Circle the British coins and notes.

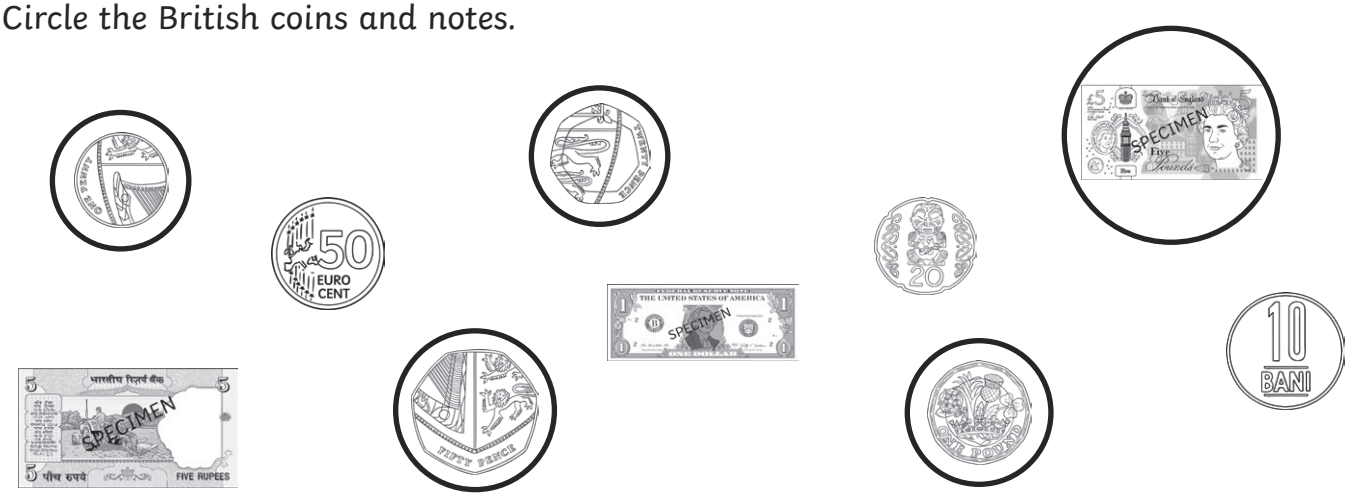

C: Add the two coins together to give you the total.

Coin 1	Coin 2	Total
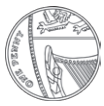	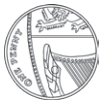	**2p**
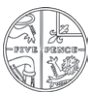	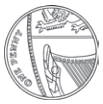	**6p**
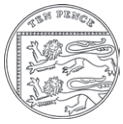	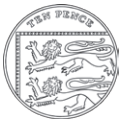	**20p**

Coin 1	Coin 2	Total
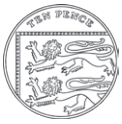	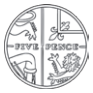	**15p**
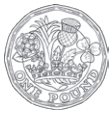	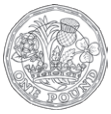	**£2**
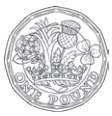	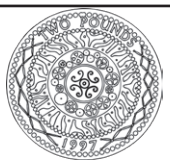	**£3**