10.02.21
WALT: Solve problems using knowledge of odd and even numbers
Independent/Supported/LA

1 Circle the mistakes.

Odd	Even
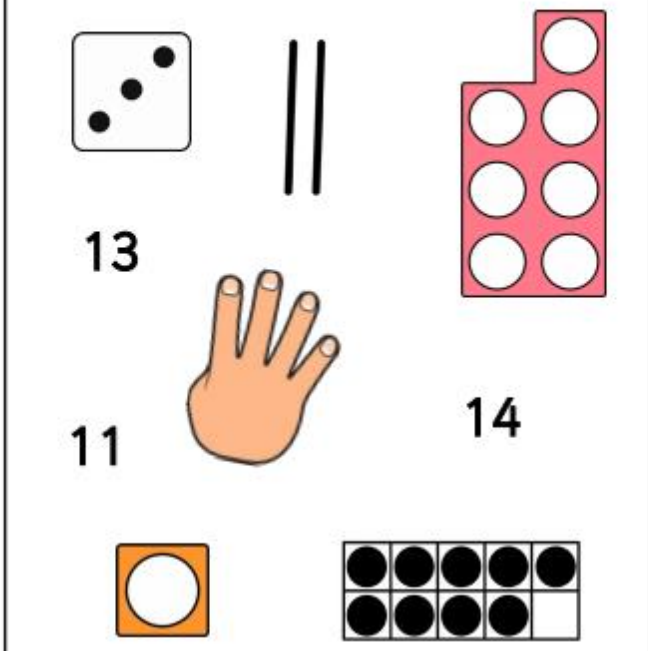	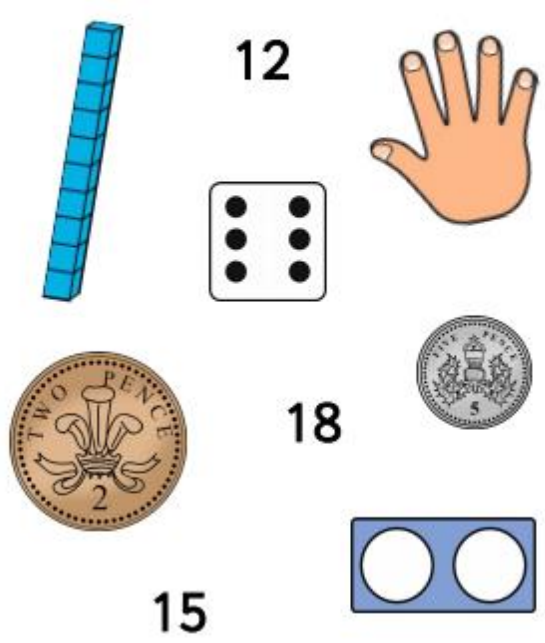

2 Draw a picture to represent:

Odd	Even

3 Is 15 an even number? How do you know? _____

_____

4 I have a 2-digit number between 10 and 20. My number is even.
What could my number be? List all the possible answers below.
