1 A short piece of train track is 5 cubes long.

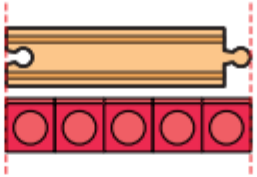

A long piece of train track is 9 cubes long.

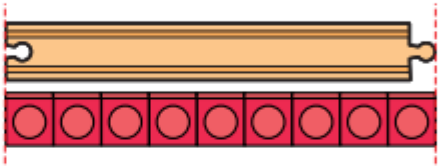

a)

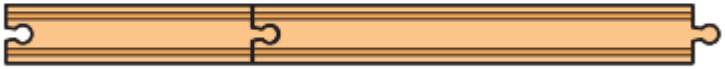

A short and long piece are put together.

What is the total length of the two pieces?

5 + 9 = ☐ cubes

b)

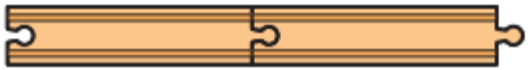

What is the total length of two short pieces?

9 + 9 = ☐ cubes

2 Mo uses paper clips to measure the length of some objects.

Object	Number of paper clips
scissors	7
book	12
pencil	8
rubber	3

a) What is the total length of the scissors and the book? 2 + 12 = __

b) What is the total length of the pencil and the rubber? __ + __ = __

c) Which two objects measure 10 paper clips in total? __ + __ = 10

d) Which two objects measure 15 paper clips in total?

Is there more than one answer?